Computer Methods of Analysis of Offshore Structures
Prof. Srinivasan Chandrasekaran
Department of Ocean Engineering
Indian Institute of Technology, Madras

Module - 01
Lecture – 15
Example problem - Planar non-orthogonal structure

(Refer Slide Time: 00:16)

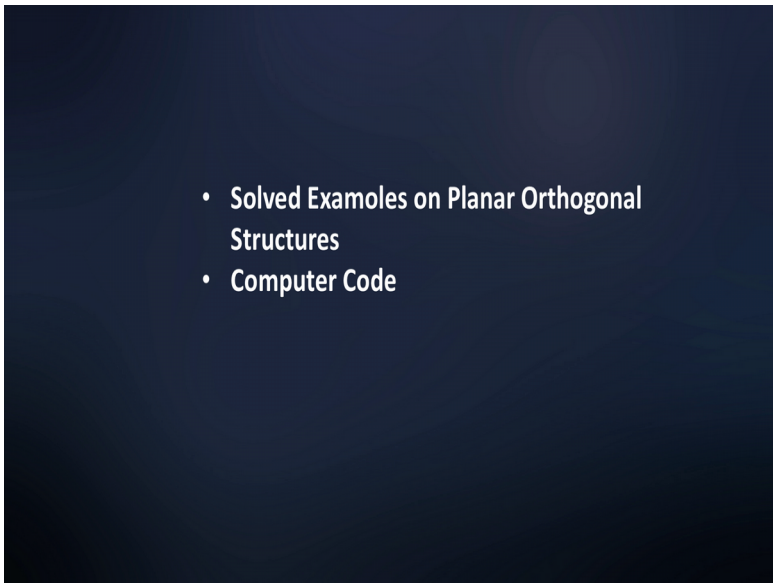

(Refer Slide Time: 00:39)

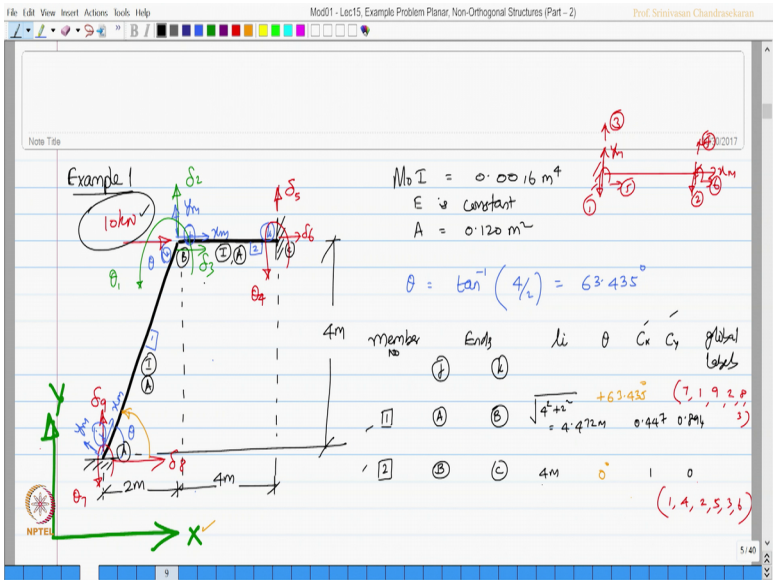

Let us estimate the joint load vector because if you look at the figure the structure does not have any member loading it has only one load in the joint. So, directly I can write the joint load vector because there are no fixed end moments generated by the loads on the member. So, one carefully can observe that this 10 kilo Newton load is applied along with the degree of freedom which is 3 remaining all joint loads are practically 0.

(Refer Slide Time: 01:12)

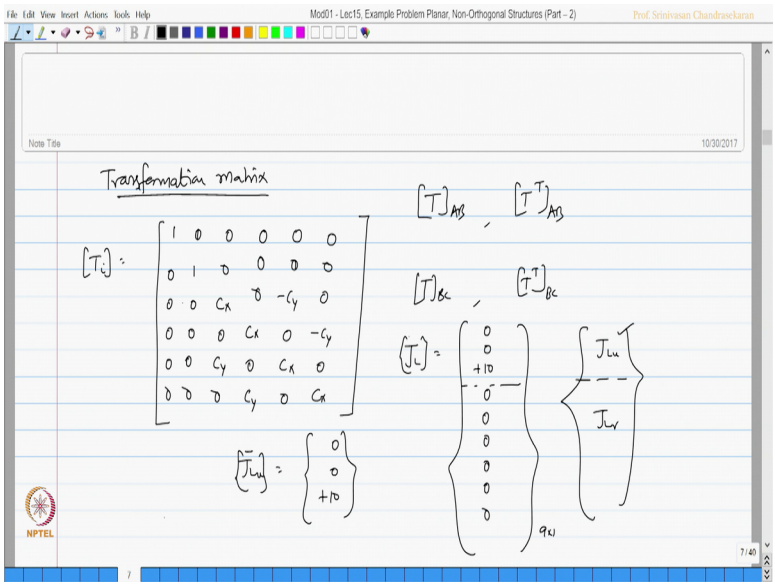

So, with thus logic the joint load vector can be entered as 0 0 plus 10. So, there are 12, 1 2, 3, 6; I mean 9 values; is it not there is a 9 degree of freedom, here we have total 9 degrees of freedom; is it not. So, we have 9 the vector is 9 by 1. So, one can make a sub matrix of this. So, this is J L unrestrained and this is J L restrained why unrestrained there are 3 unrestrained degrees of freedom for this problem, there are 3 green unrestrained degrees of freedom; therefore, I partition this matrix at 3 let me J L u.

(Refer Slide Time: 02:46)

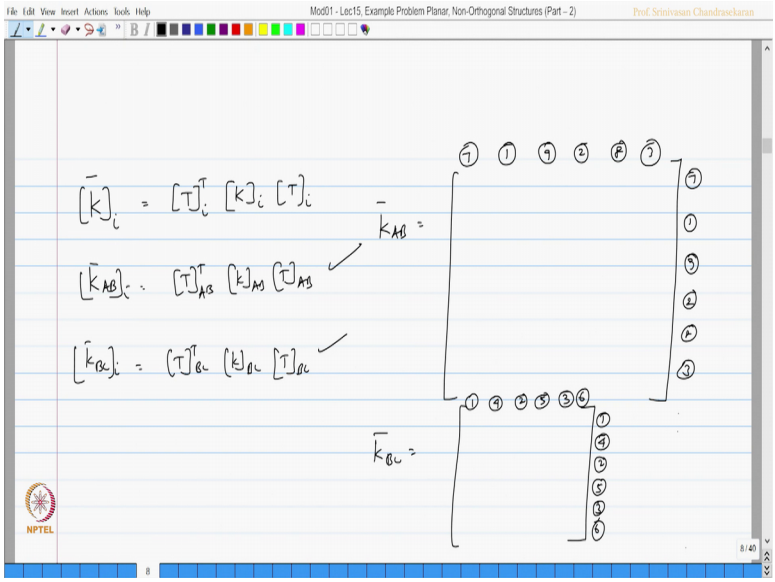

So, J L u is actually 0 0 plus 10. In fact, I can call this a J L u bar; is it not because these degrees of freedom are related to the reference axes system x y, I get the J L bar. Once I get that I can now find the total stiffness matrix. First let me find K bar of each member as T transpose of the ith member with K of the ith member with T of the ith member. So, now, I can do this for K A B which will be T transpose of A B K of A B and T of A B, then I do this for B C which will be T transpose of B C; K of B C and then T of B C.

Now, K A B will have labels K A B K bar; A B will have now labels you can be identify this labels 7, 1, 9, 2, 8, 3; is it not. So, 7, 1, 9, 2, 8, 3 these are global labels. So, 7, 1, 9, 2, 8 and 3 there are global labels. Similarly I can also find for K B C bar which will again be a 6 by 6 the labels will be 1, 4, 2, 5, 3, 6, 1, 4, 2, 5, 3, 6. So, what I do; I assemble this matrix and get K total.

(Refer Slide Time: 04:42)

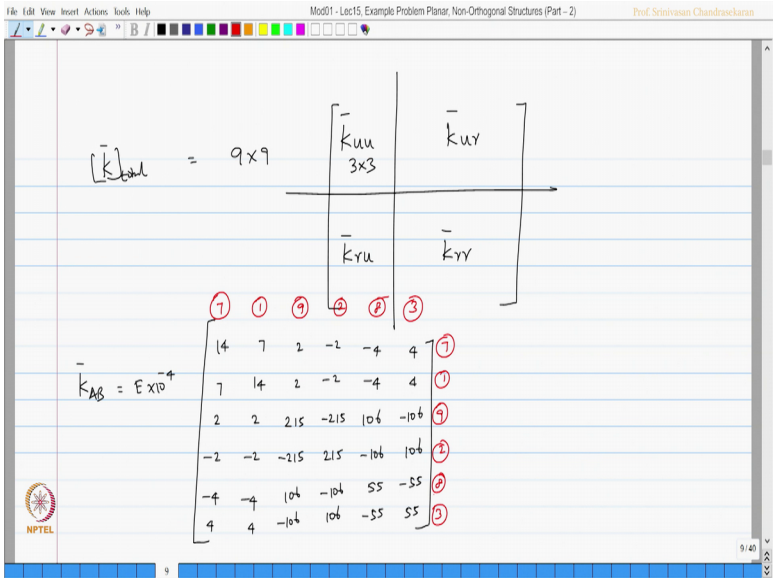

I get K bar total which will be a 9 by 9 matrix which will contain a partition sub matrices this will be K u u; this is K u r; this is K r u; this is K r r; all will be bars because this is K bar all will be with reference to the reference axes x y system now.

K u u will be of size 3 by 3; I plug out K u u and K u u bar for this structure can be worked out from the program which we get this as E into10 power minus 4. Before that let us write down the values of let us write down for simplicity write down the values of K bar A B which is E into 10 power minus 4; 14, 7, 2 minus 2 minus 4, 4, 7, 14, 2 minus 2 minus 4, 4, 2, 2, 2, 1, 5 minus 2, 1, 5, 1, 0, 6 minus 1, 0, 6 minus 2 minus 2 minus 2 1, 5, 1, 5 minus 1, 0, 6, 1, 0, 6 minus 4 minus 4, 1, 0, 6 minus 1, 0, 6, 55 minus 55. 4, 4 minus 1, 0, 6, 1, 0, 6 minus 55; 55 the labels will be 7, 1, 9, 2, 8, 3 7, 1, 9, 2, 8, 3 just for a K A B.

(Refer Slide Time: 07:30)

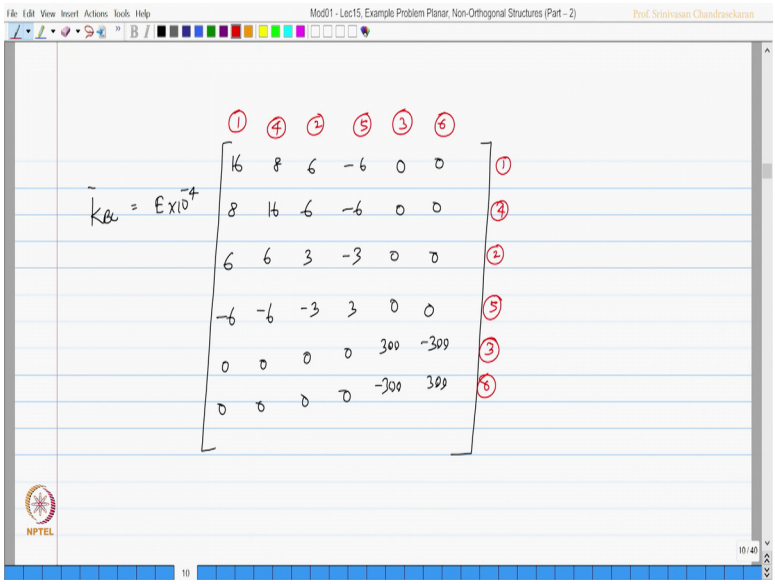

Let us do it for K bar B C which will be E 10 power minus 4, 16, 8, 6 minus 6, 0, 0, 8, 16, 6 minus 6, 0, 0, 6, 6, 3 minus 3, 0, 0 minus 6 minus 6 minus 3, 3, 0, 0, 300 and minus 300; the labels will be 1, 4, 2, 5, 3, 6, 1, 4, 2, 5, 3, 6.

Now, assemble this matrix get K total then plug out K u u and we get K u u; K unrestrained bar.

(Refer Slide Time: 09:07)

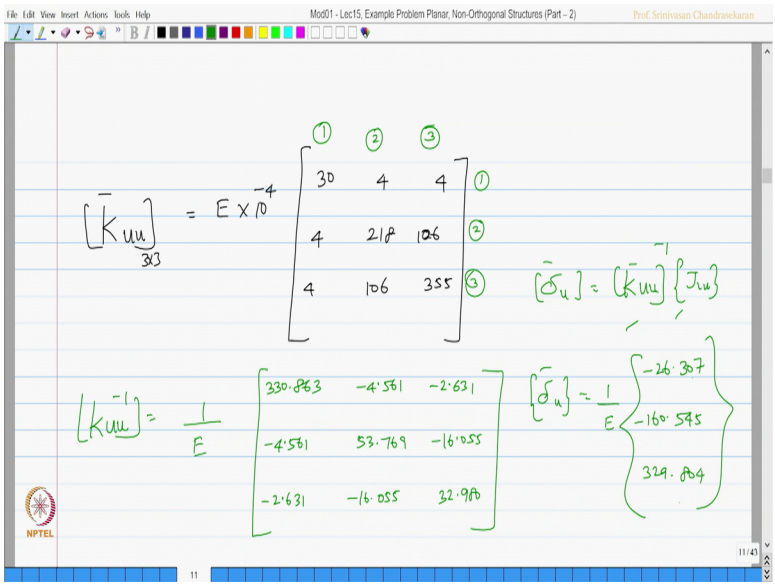

Which is 3 by 3 matrix which will be equal to E into10 power minus 4, 34, 4, 4, 2, 18, 1, 0, 6, 4, 1, 0, 6, 3, 55 and the degrees of freedom would be 1, 2 and 3 which are

unrestrained as degrees of freedom for the given problem. Let us try to find K u u inverse of this problem which will be one by E times of 330.863 minus 4.561 minus 2.631, 53.769, 32.980.

Now, I do the operation of delta u bar which will be K u u bar inverse multiplied by J L u. Now I have both of them. So, I get delta u bar as 1 by E minus 26.307 minus 160.545 and 329.804.

(Refer Slide Time: 11:19)

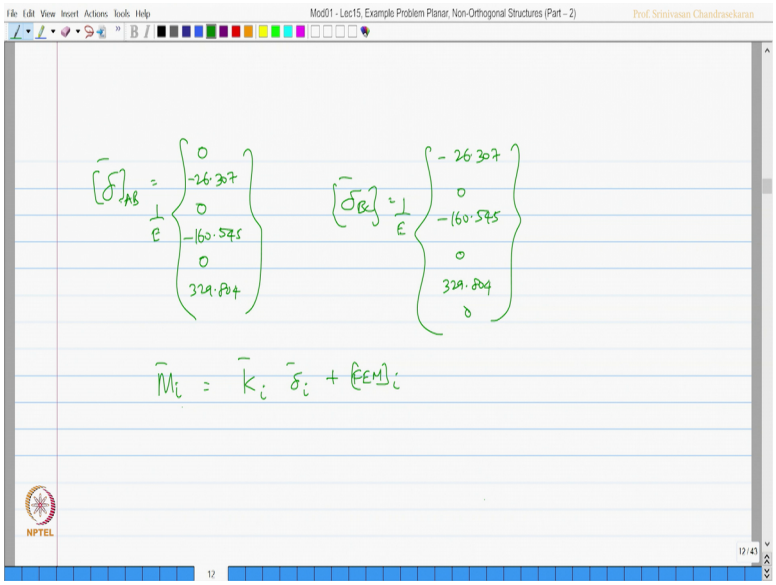

Now, I can interpret delta bar A B as A B as 6 degrees of freedom. So, the values will be 0 minus 26.307 0 minus 160.545, 0, 329.804, delta bar B C will be is 1 by E of 1 by E of minus 26.307 0 minus 160.545, 0, 329.804 and 0.

Now, I want to find M bar that is end moment and reactions of the member A B in simple terms, I can use if you want to find M bar of any ith member, I should say K bar; K bar of the ith member and delta bar of the ith member plus fixed end moments of the ith member; is it not?

(Refer Slide Time: 12:50)

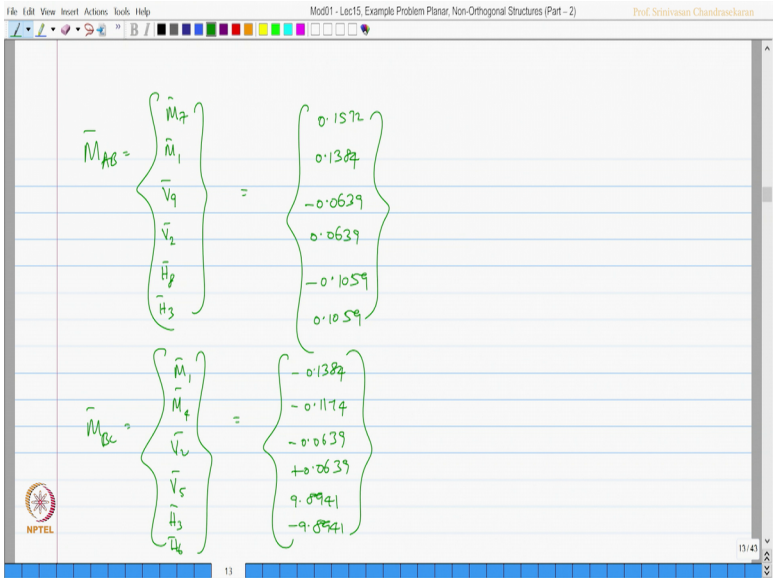

So, by this logic, I can now find M bar A B which will be looked at the degrees of freedom of A B; 7, 1, 9, 2, 8, 3; 7, 1, 9, 2, 8, 3. So, 7; rotation 1, rotation 9 and 2 are vertical reactions 8 and 3 are horizontal reactions keeping that in mind, I can say now this is M bar 7 M bar 1 rotations that is end moments.

Then vertical reactions that is along y, then horizontal reactions along x at different labels; is it not which is computed as 0.1572, 0.1384 minus 0.0639, 0.0639 minus 0.1059; 0.1059, this for M A B; let us do it for M bar B C which will be look at the labels of M bar B C M bar B C as 1, 4, 2, 5, 3, 6. So, 1 and 2 are 1 and 4 are rotations that is end moments 2 and 5 are vertical reactions 3 and 6 are horizontal reactions keeping that in mind, I can now write M bar 1, M bar 4, V bar 2, V bar 5, H bar 3 and H bar 6; is it not.

So, which will be actually equal to minus 0.1384 minus 0.1174 minus 0639 plus 0639, 9.8941 minus 9.8941; let us see the computer program how this works.

(Refer Slide Time: 15:05)

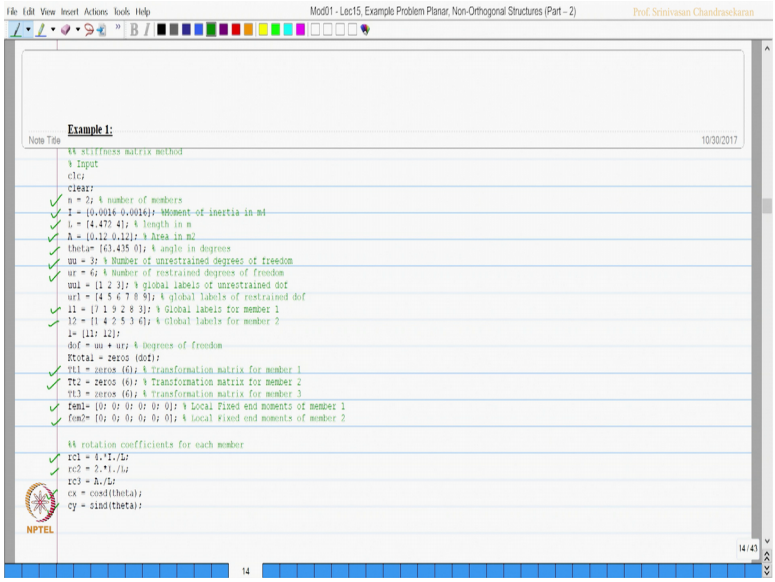

So, this is the problem there are 2 members in the problem; is it not; let us use the green color, there are 2 members in the problem, I values are given as per the input length as the members are given area of cross sections given in square meters thetas computer for each member.

So, we need C x, C y to calculate. So, that has been done here C x, C y; there are 3 unrestrained degrees and 6 restrained degrees the labels of unrestrained of 1, 2, 3 and labels of restrained are 4 to 9 as you see here. So, then we have the local member labels the global member labels for 1, 7, 1, 9, 2, 8, 3 which is as same as this see here 7, 1, 9, 2, 8, 3 which is same as this you can see here 7, 1, 9, 2, 8, 3; similarly 1, 4, 2, 5, 3, 6, then obtain the transformation matrix for member 1 and member 2.

(Refer Slide Time: 16:30)

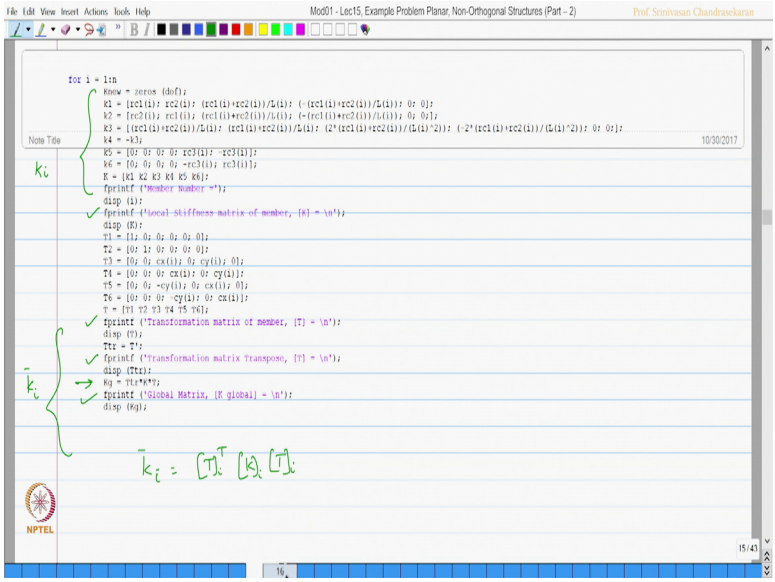

Once this is completed; find the fixed end moments in this problem, they are 0, find the rotation coefficients and the axes stiffness coefficient, they got the values, once this is completed, obtain the stiffness matrix for each member. So, obtain K i local. So, print the local stiffness matrix, then find the transformation matrix and transpose matrix an obtain K global. So, now, here you get K bar of i which is nothing, but K bar of i is T transpose K T of i; is it not. So, T transpose T transpose K T of i, we got K bar i of each member, once I get that we compute the F E M bar and find the stiffness matrix as total structure plug out unrestrained stiffness matrix and get the inverse that is we got K u u bar and we got K u u bar inverse.

(Refer Slide Time: 17:16)

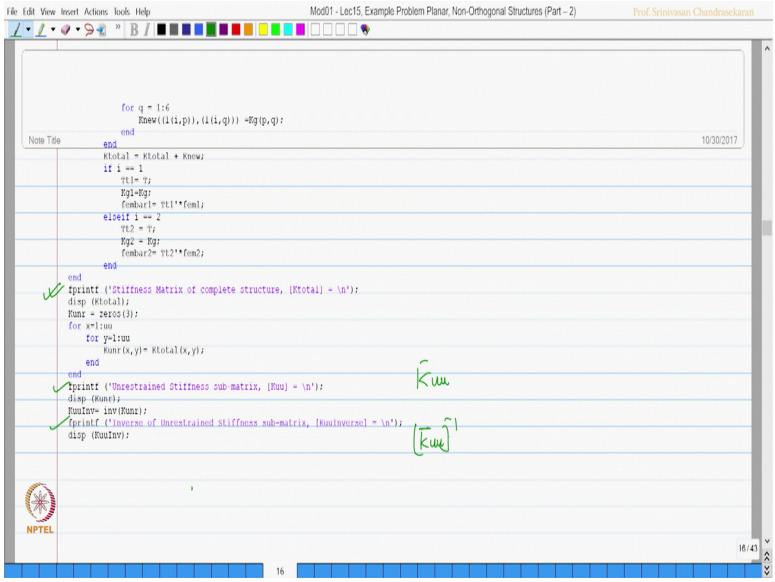

(Refer Slide Time: 17:39)

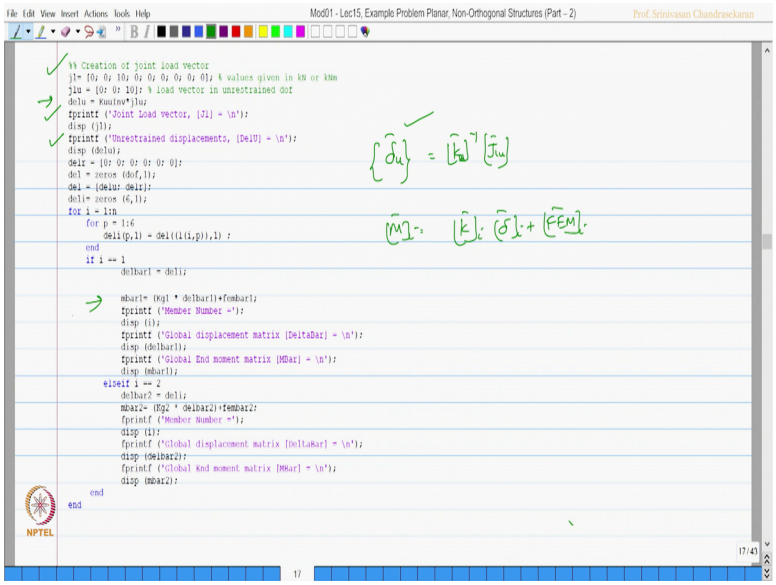

Once I get that I create the load vector create the joint load vector unplug out the unrestrained joint load vector, then I find the unrestrained displacement which will be unrestrained displacement in global degree will be K bar inverse u u inverse J L u we got this, once I obtain; I can find M bar of ith member as K bar of the ith member with delta bar of the ith member plus f E M bar of the ith member which is the equation here look at the results.

(Refer Slide Time: 18:32)

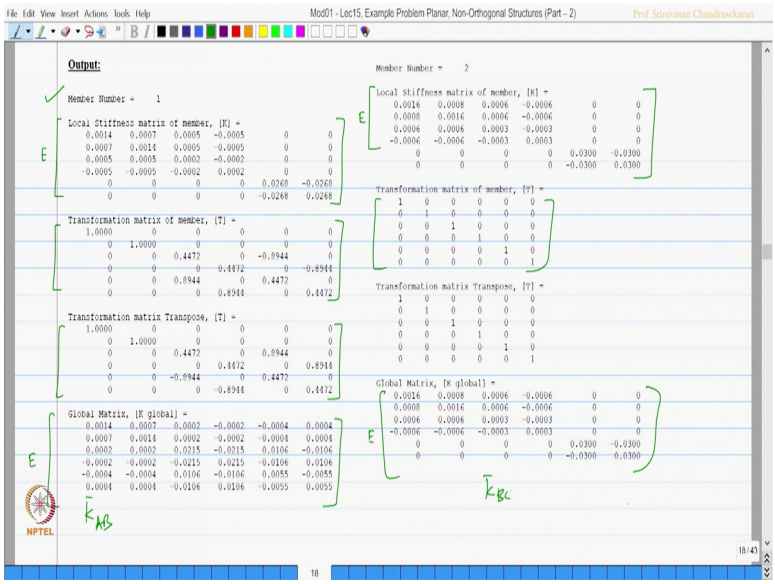

So, this is my member 1, this is my stiffness matrix local of the member 1, this is my transformation matrix of the member 1, this is transpose of the matrix, this is K bar that is K global of member 1.

Similarly, we get local matrix for member 2 transformation matrix. So, there is a multiplier here E, there is a multiplier here E, there is a multiplier here E, again there is a multiplier here in K bar E. So, this is actually K bar A B. Now this is actually K bar B C.

(Refer Slide Time: 19:17)

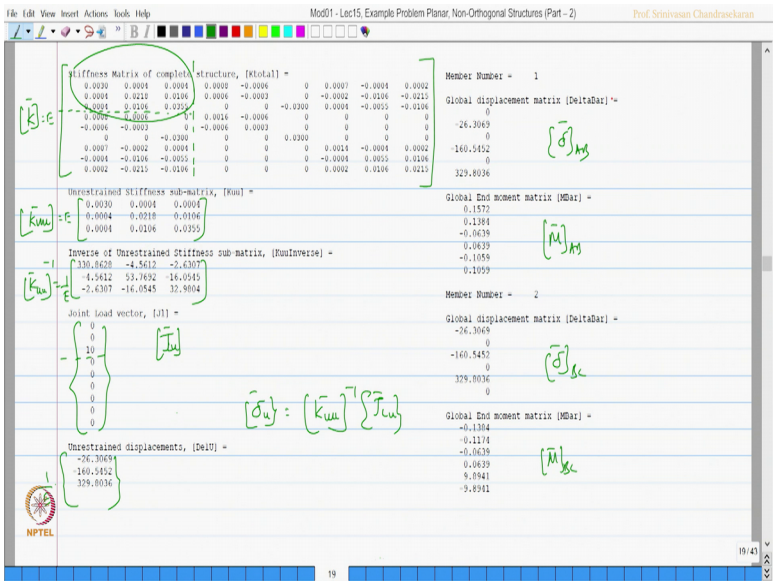

Once I have this, I assemble this and get the total stiffness matrix which is 9 by 9 which is K bar total where E is constant out; from this I plug out only the sub matrix which is u u which is 3 by 3. So, I plug out only this matrix and write this has K u u bar with E outside; is it not.

Then I invert this matrix, I get K bar u u inverse with 1 by E out, then I get the joint load vector I partition this, I get J L u V bar, then I find del u which is nothing, but del bar u this K u u bar inverse of J L bar u, I get this which will be 1 by E times of this, then we find del bar of the member A B, then we find M bar of the member A B, similarly del bar of the member B C and M bar of the member B C, let us plot these results and show how do they match.

(Refer Slide Time: 20:56)

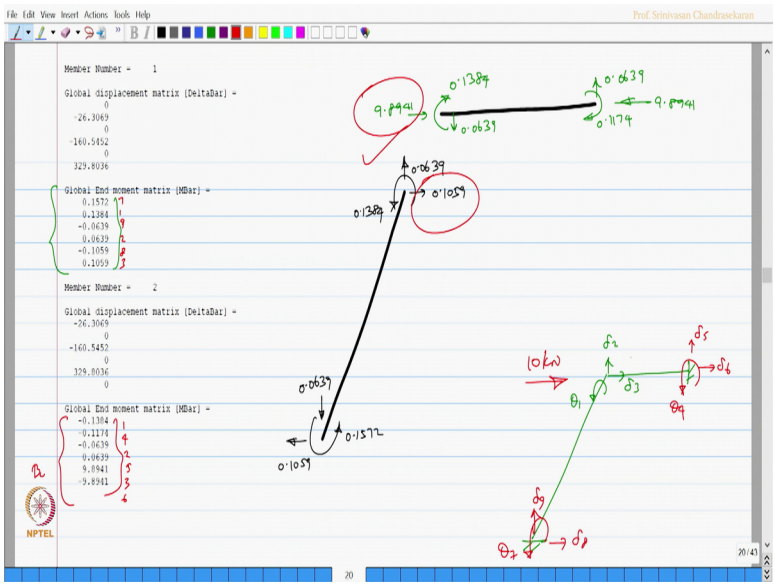

So, let us show these results. This is my original structural system. So, you know this is my M bar of member 1; the degrees of freedom of the structure if you remember, I am just marking them again; this was theta 1, delta 2, delta 3 and theta 4, delta 5, delta 6, theta 7, delta 8 and delta 9. So, for the member 1, the labels could be you know the labels are 7, 1, 9, 2, 8, 3 rotations, then along y and along x, similarly for the member B C will be 1, 4, 2, 5, 3, 6, correct; 1, 4, 2, 5, 3, 6.

Let us now interpret the results 0.1572; let me write down the values this is positive. So, anticlockwise 0.1572 is plus again. So, 0.1384, then 9; 9 is here is minus. So, downward 0.0639, then 2 which is plus positive 0.0639, then 8 is minus. So, this way which is

0.1059 and 3 which is positive. So, let us say 0.1059 that is the E multiplier; in all this cases, E is constant this for member 1.

Let us do it for member 2. So, member 2 the labels are 1. So, let us say 1 minus. So, it is going to be clockwise which is 0.1384 and 2 is also negative. So, clockwise 0.1174, then 2 is negative. So, downward 0.0639 and 5 is positive. So, upward 0.0639, then the degree of freedom 3 is positive. So, 9.8941 and this is negative which is 9.8941.

So, friends; if you look at this problem, this problem was applied to load of 10 kilo Newton here which actually amounts to 9.841 plus point. So, 10 it is exactly matching that is how the problem is solved. So, it is very interesting friends in this lecture, we understood the computer program for solving a non-orthogonal structure, we have marked that labels and degrees of freedom unrestrained restrained followed. The exact procedure what we discussed in the derivation and did the coding exactly on the same line and got the answers which is being solved for this problem.

I hope you will understand and practice this particular problem again with the coding given on the screen, I will you obtain the same set of results.

Thank you very much.